Hide-a-Saurus Addition to 10

Add the number of dinosaurs and write your answers in the boxes.

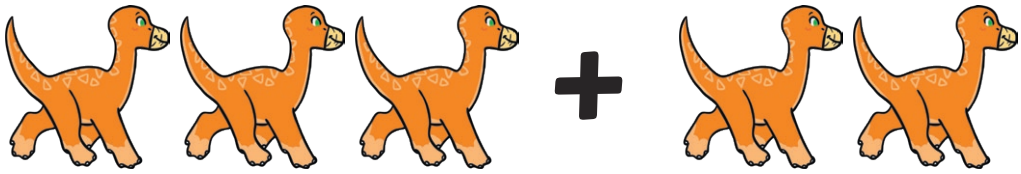

+ = ☐

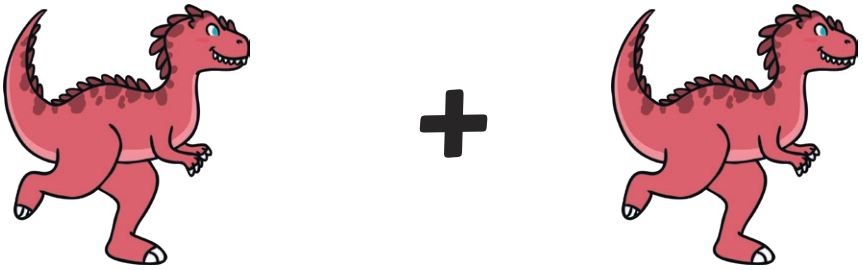

+ = ☐

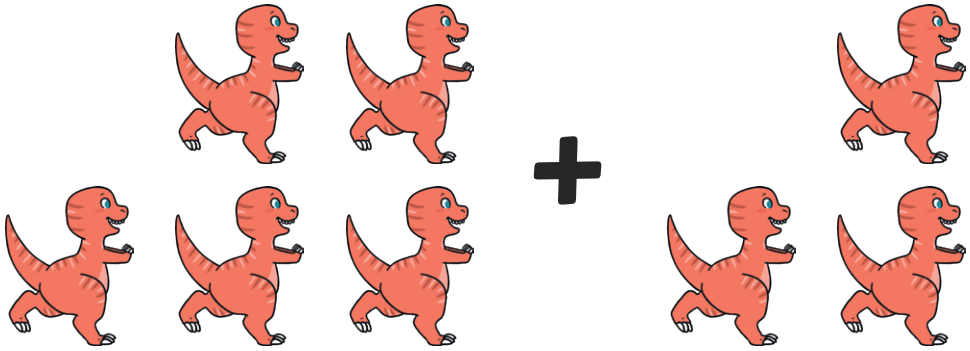

+ = ☐

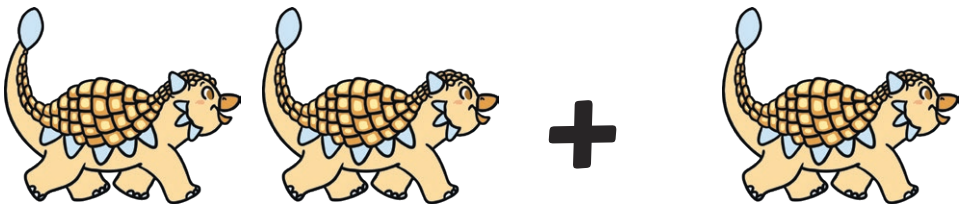

+ = ☐

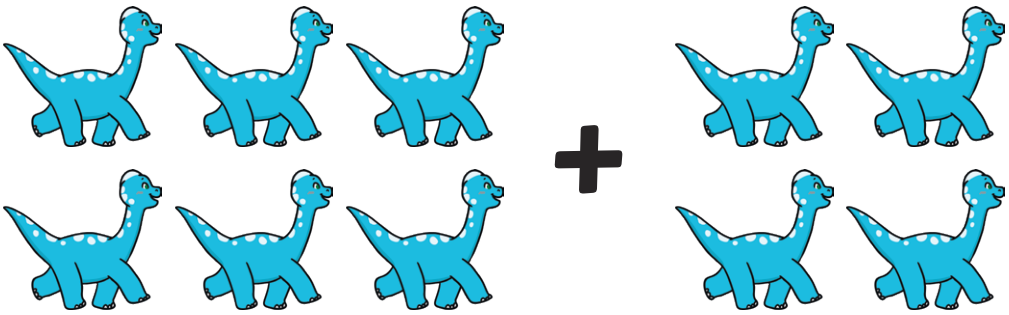

+ = ☐

twinkl ORIGINALS

Join **Book Club** to receive printed copies of Originals stories each half-term. Visit twinkl.co.uk/book-club

twinkl Quality Standard Approved

Hide-a-Saurus Addition to 10

Solve the calculations and write your answers in the boxes.

1 + 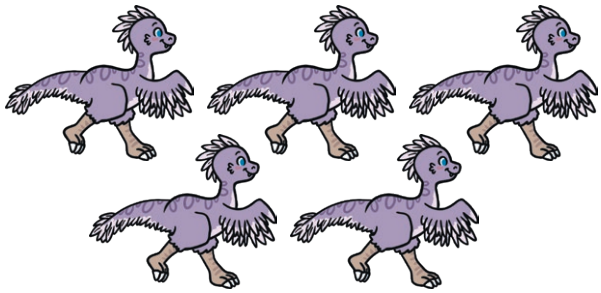 =

4 + 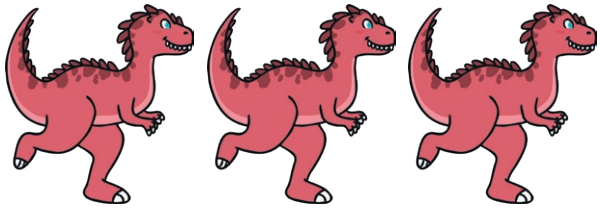 =

5 + 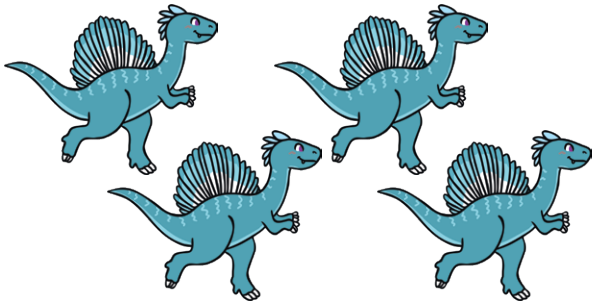 =

3 + 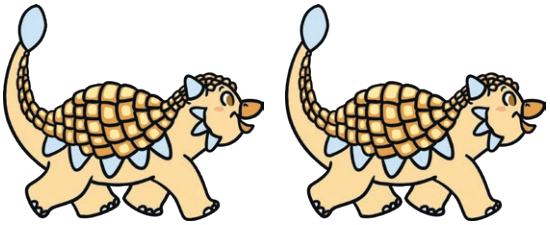 =

7 + 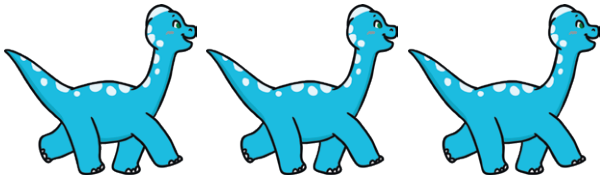 =

twinkl ORIGINALS

Join **Book Club** to receive printed copies of Originals stories each half-term. Visit twinkl.co.uk/book-club

twinkl Quality Standard Approved

Hide-a-Saurus Addition to 10

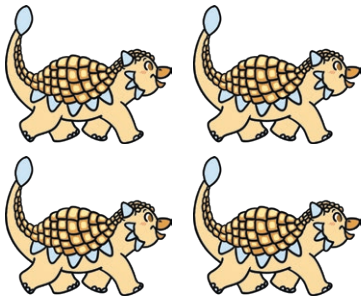

Work out the calculation and write the missing numbers in the boxes.
Then, write the number sentences on the lines below.

+ ☐ = 8

6 + 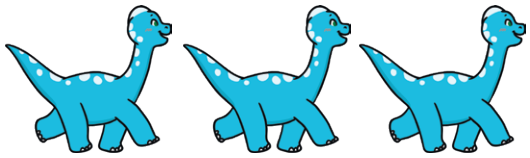 = ☐

5 + 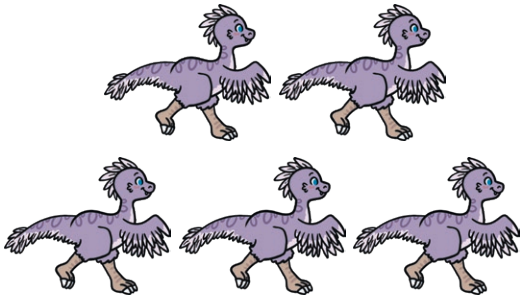 = ☐

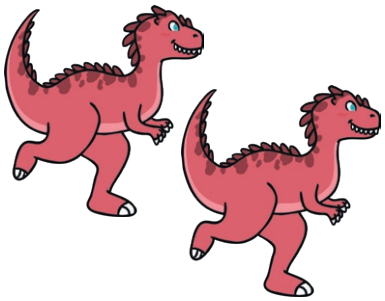 + 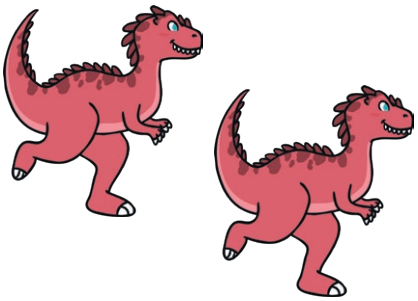 = ☐

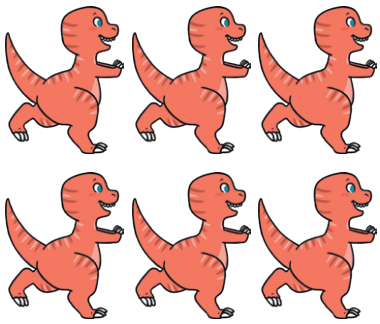

+ ☐ = 10

twinkl ORIGINALS

Join **Book Club** to receive printed copies
of Originals stories each half-term.
Visit twinkl.co.uk/book-club

twinkl Quality Standard Approved