Easter Themed Maths Activity Book

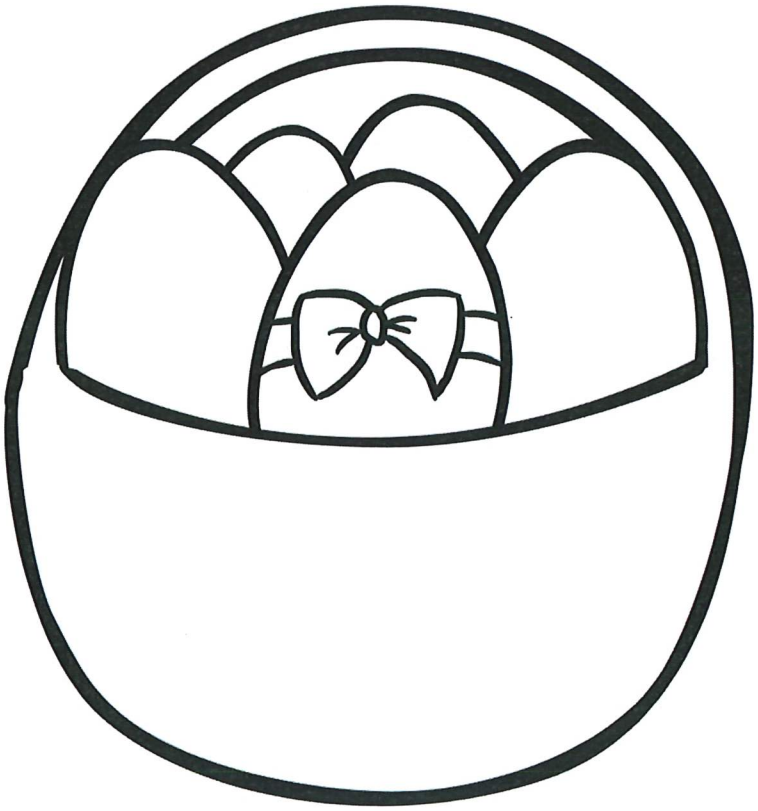

My Name is _____

twinkl visit twinkl.com

Easter Egg Colour by Number

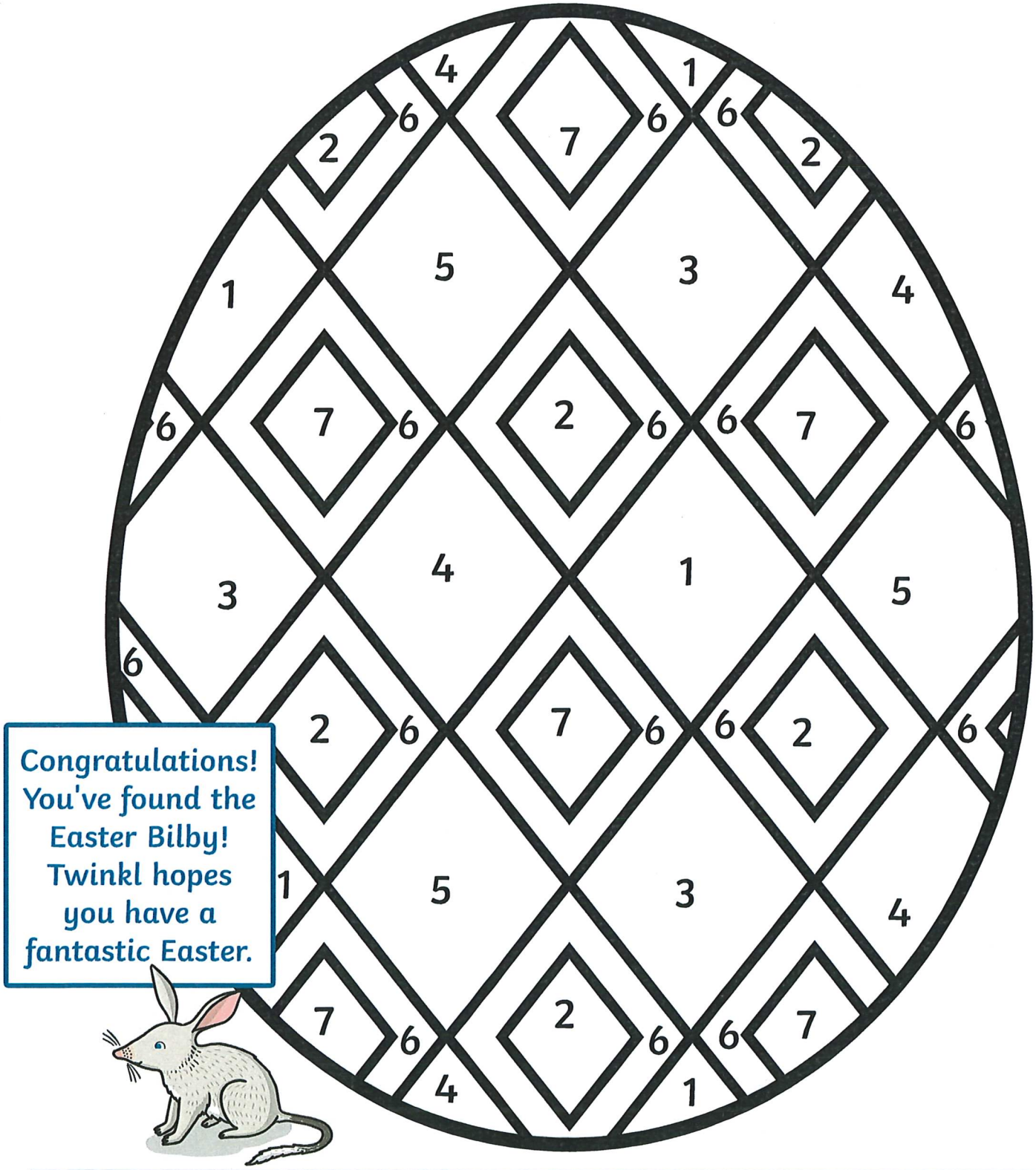

1 = Yellow 2 = Orange 3 = Green 4 = Red

5 = Purple 6 = Blue 7 = Pink

Congratulations! You've found the Easter Bilby! Twinkl hopes you have a fantastic Easter.

Roll, add and colour!

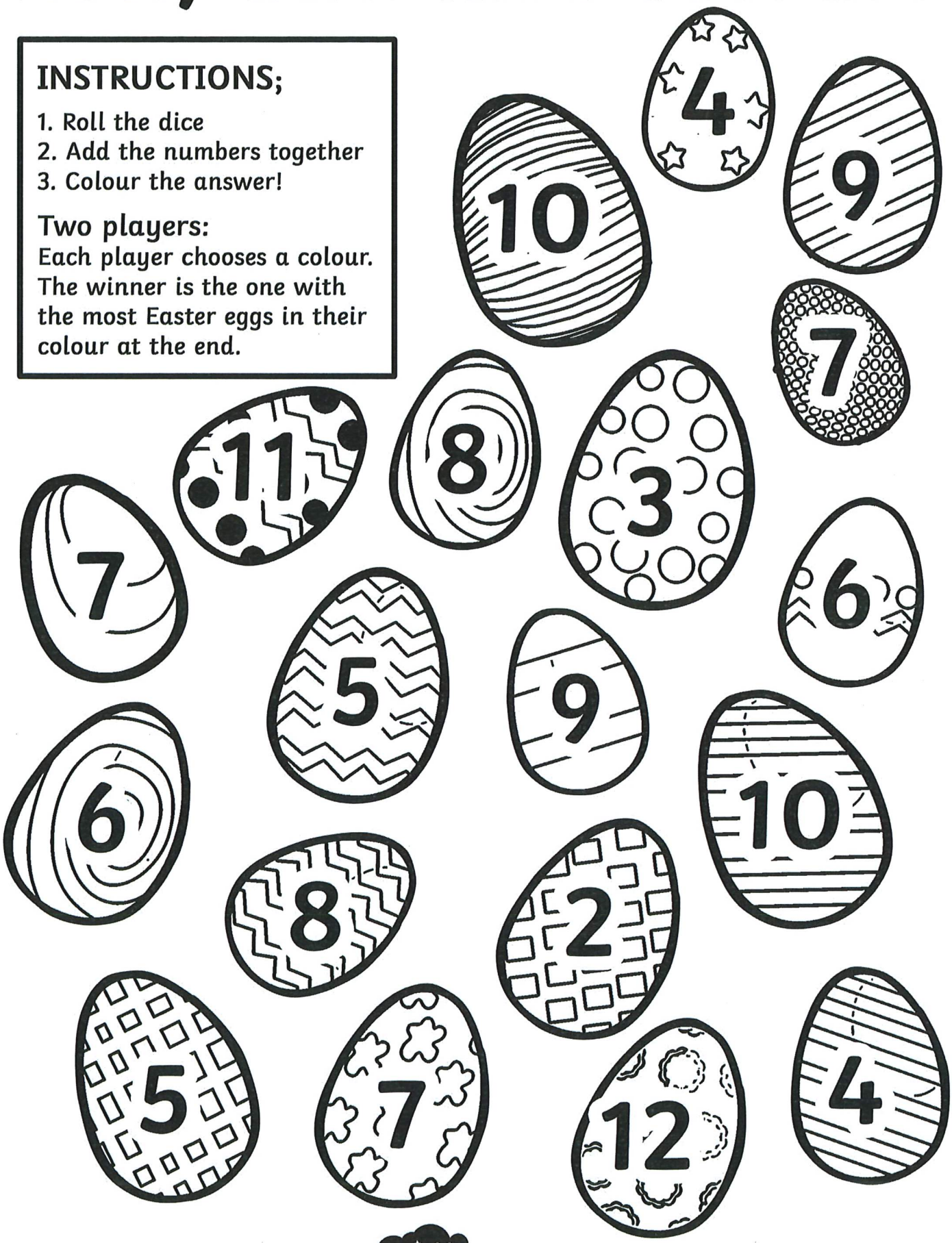

INSTRUCTIONS;

1. Roll the dice
2. Add the numbers together
3. Colour the answer!

Two players:
Each player chooses a colour. The winner is the one with the most Easter eggs in their colour at the end.

twinkl visit twinkl.com

Easter Egg Number Bonds to 10

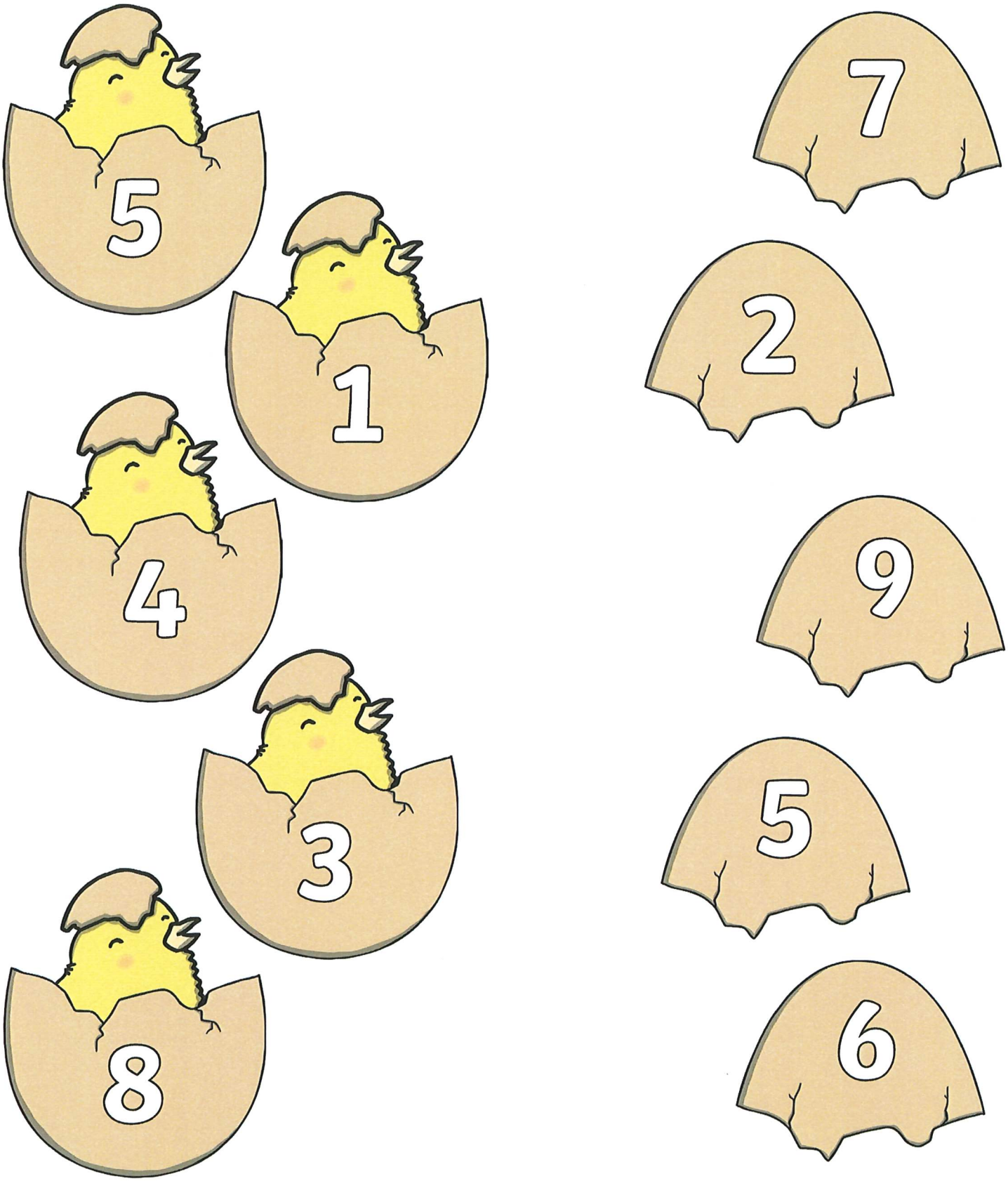

The chicks have hatched! Look at the numbers on the eggs and draw lines to join the pieces together to make a total of 10.

visit twinkl.com

Eggs in Nests Addition

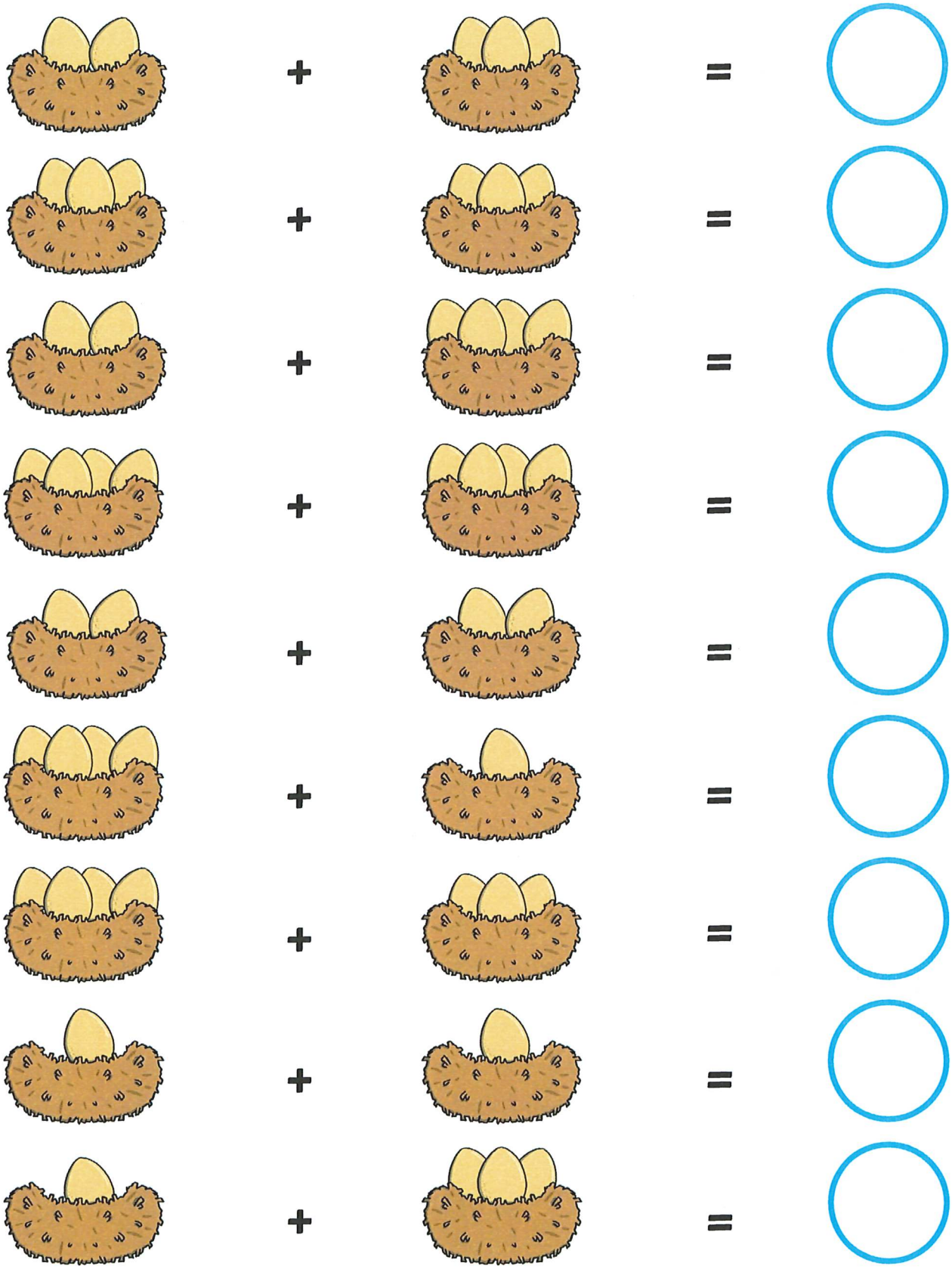

Write the answers in the circles.

visit twinkl.com

Easter Block Diagram

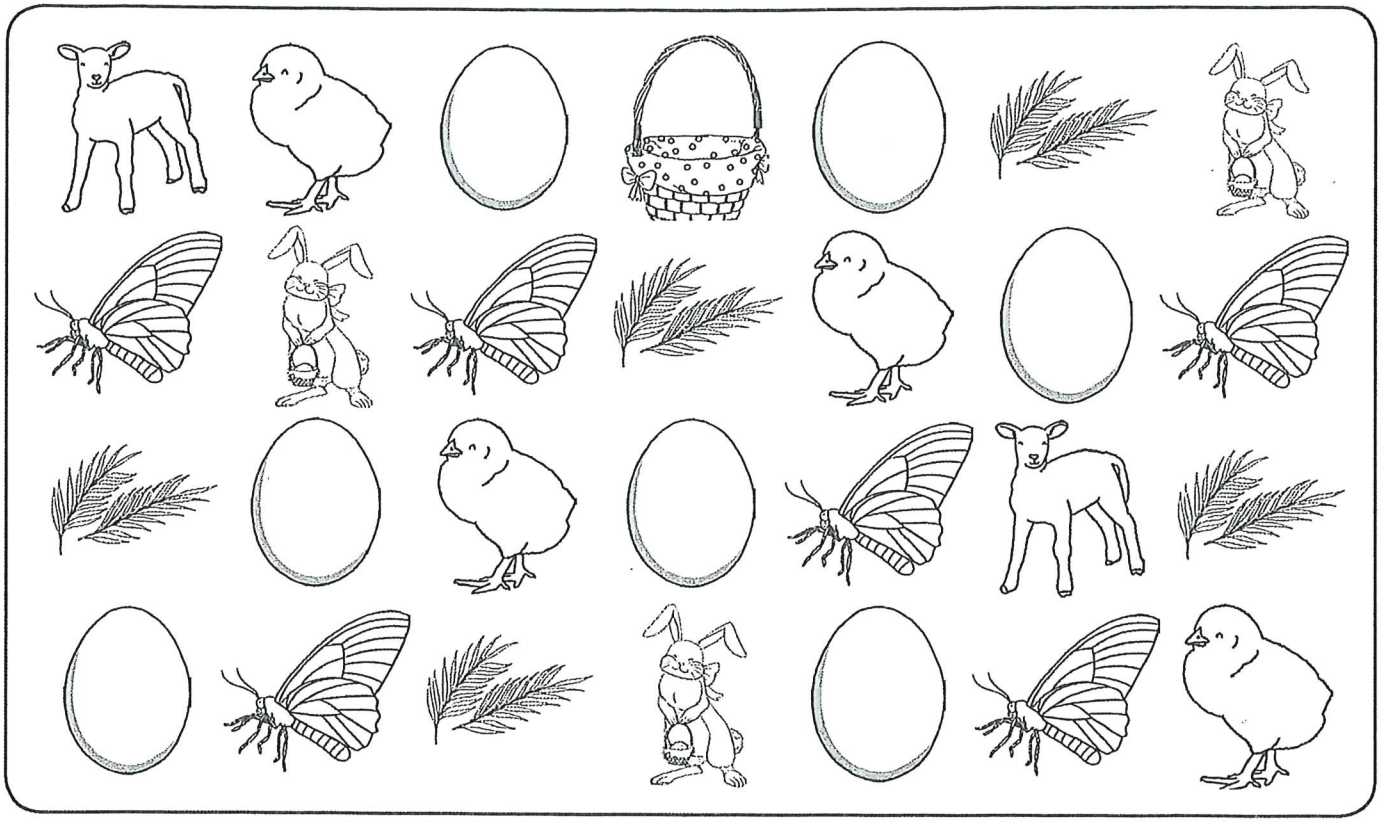

Colour a box for each item that you find.

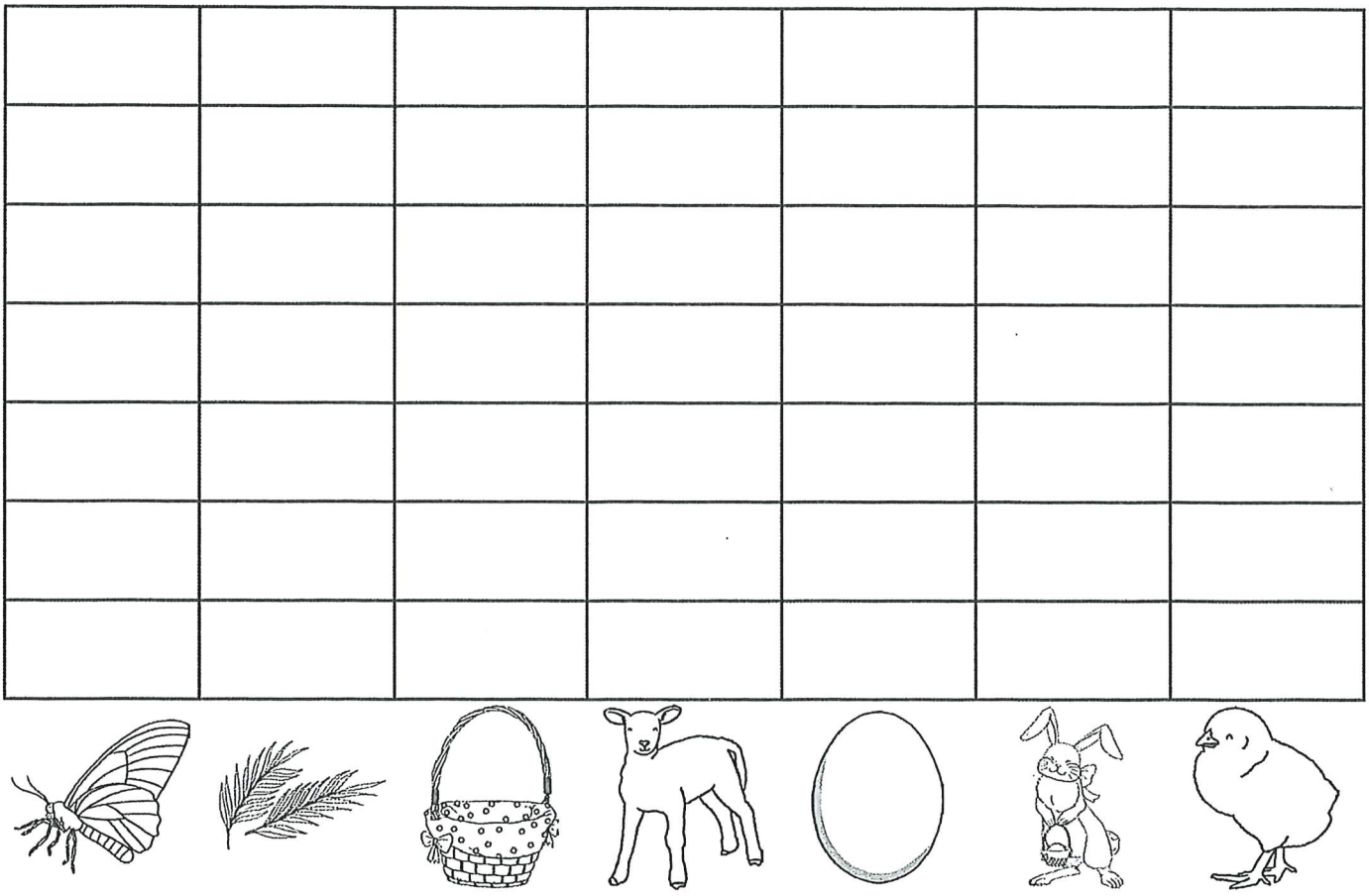

What was the most popular item?

Which item had fewer?

twinkl

visit twinkl.com

twinkl Quality Standard Approved

Chicks and Eggs
Ten-Frame Addition

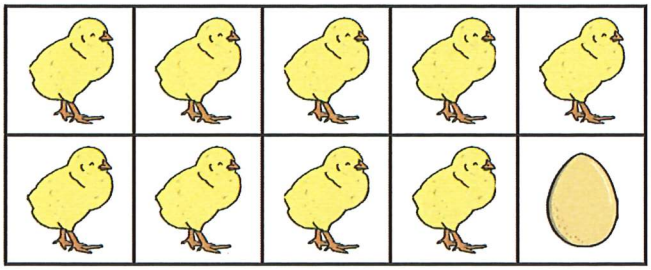

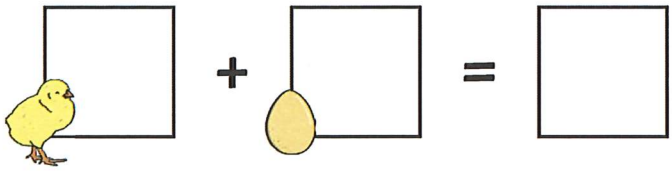

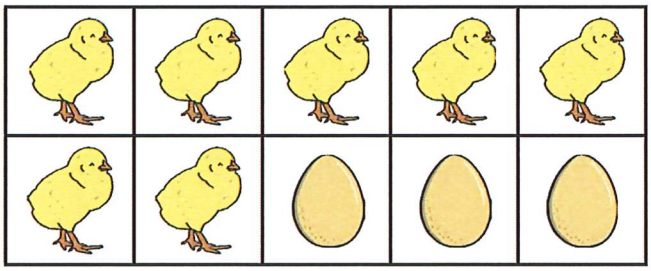

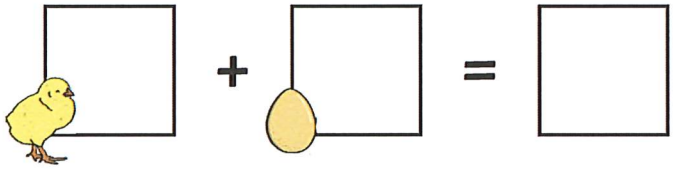

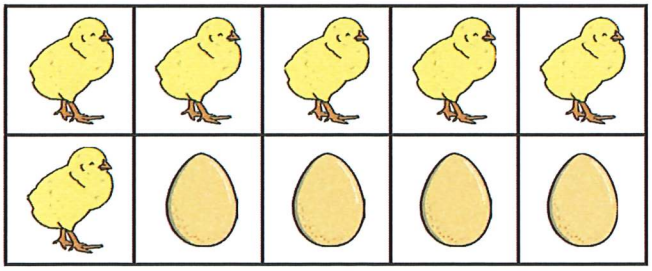

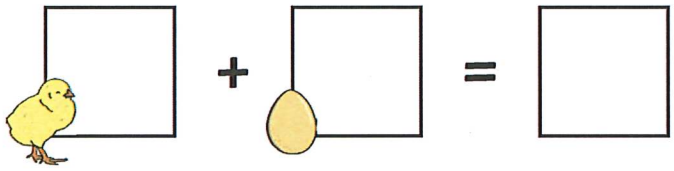

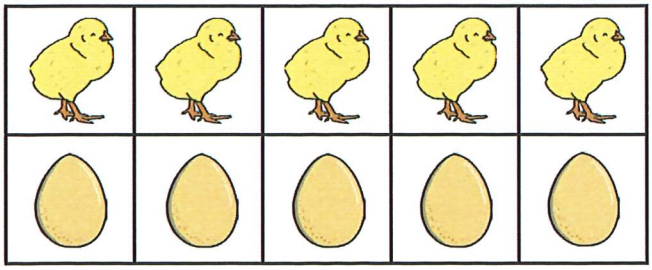

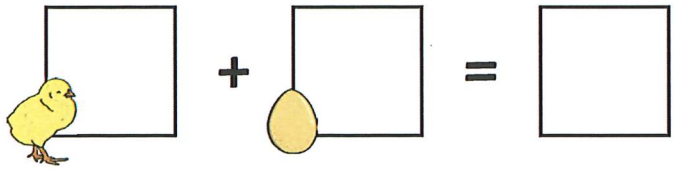

Count the chicks and eggs shown in each ten-frame and write an addition sum. What different ways can you find to make 10?

visit twinkl.com

Easter Doubling

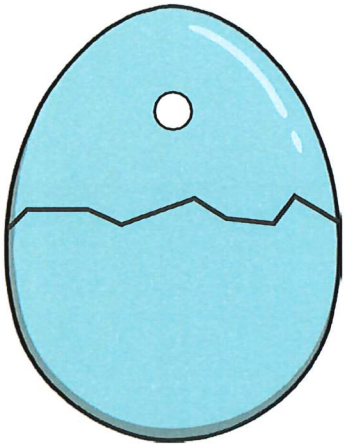

Double 1 is _____.

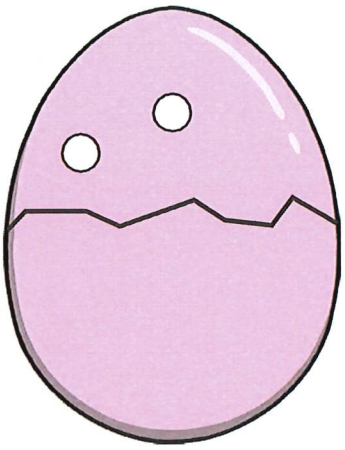

Double 2 is _____.

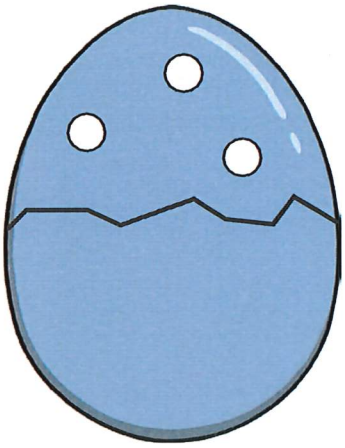

Double 3 is _____.

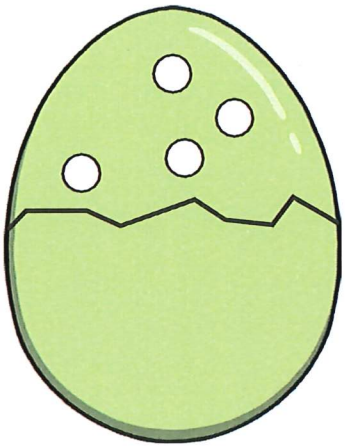

Double 4 is _____.

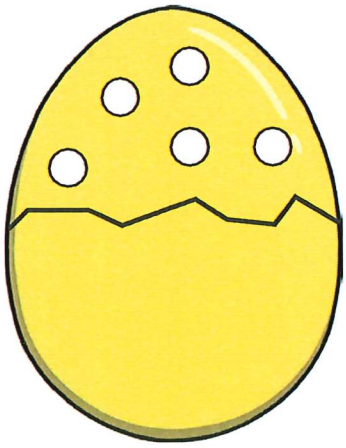

Double 5 is _____.

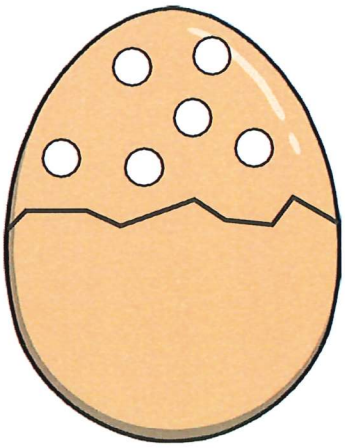

Double 6 is _____.

Easter Odd and Even

Pair the easter items shown below by drawing circles around them. Then, write the number of items and say whether it is odd or even. The first one has been done for you.

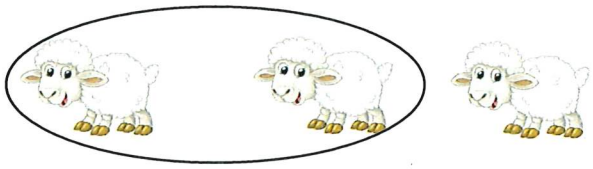	3	odd even
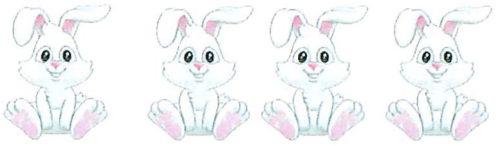		odd even
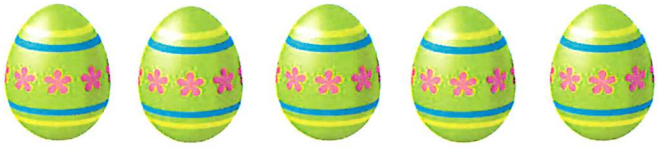		odd even
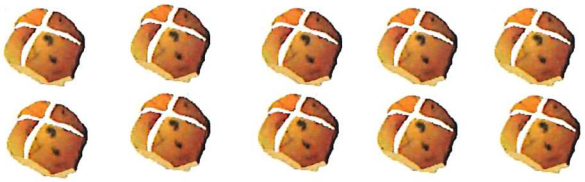		odd even
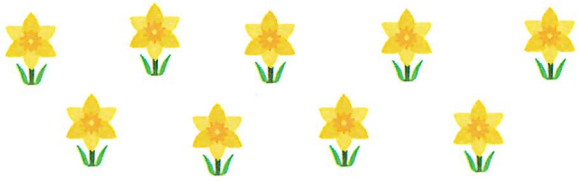		odd even
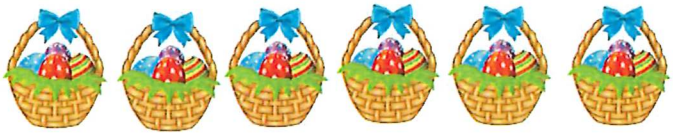		odd even
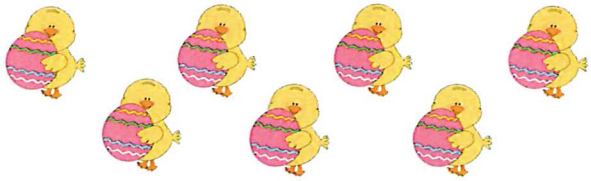		odd even

Easter Make a Pattern

twinkl

visit twinkl.com